Regular or Irregular Polygons

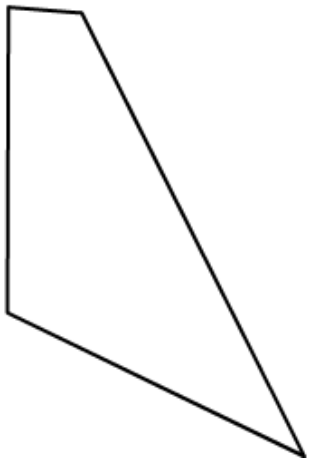

Is this shape a Regular Polygon?

Yes ☐

No ☐

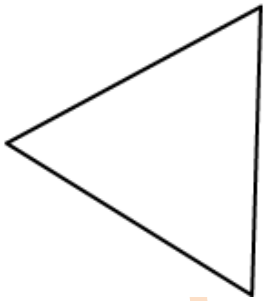

Is this shape a Regular Polygon?

Yes ☐

No ☐

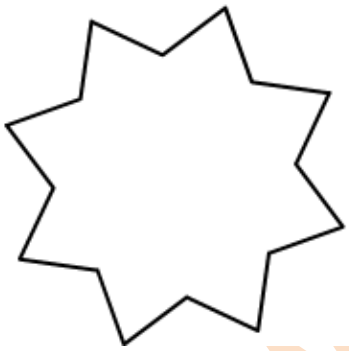

Is this shape a Regular Polygon?

Yes ☐

No ☐

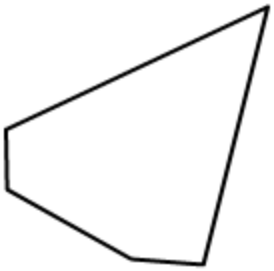

Is this shape a Regular Polygon?

Yes ☐

No ☐

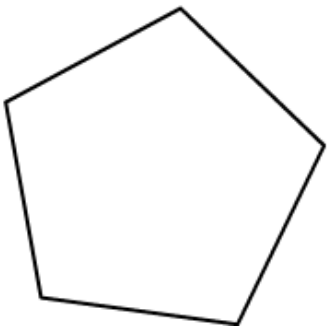

Is this shape a Regular Polygon?

Yes ☐

No ☐

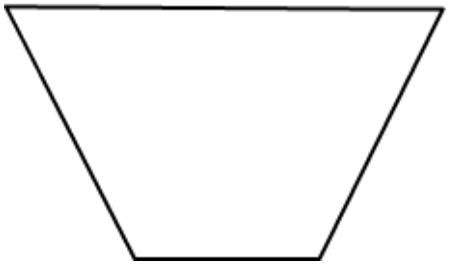

Is this shape a Regular Polygon?

Yes ☐

No ☐