Select all the triangles?

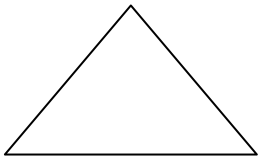

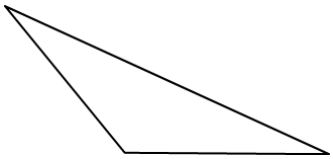

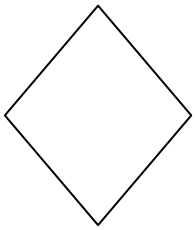

Which of these is a Quadrilateral?

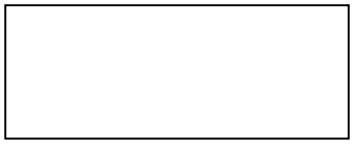

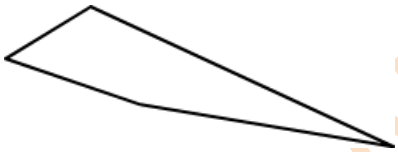

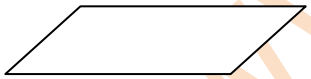

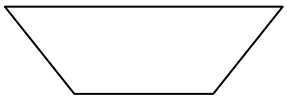

Select all the nonagons.

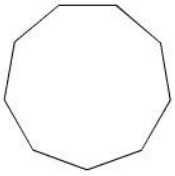

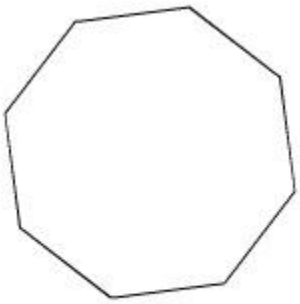

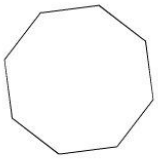

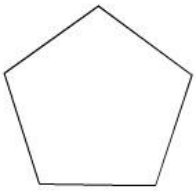

What is this?

Hexagon

Pentagon

Polygon

Quadrilateral

www.K6Math.com