Which of these is a rhombus?

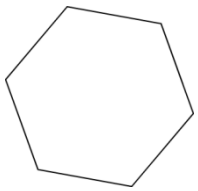

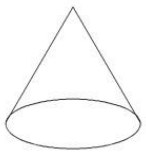

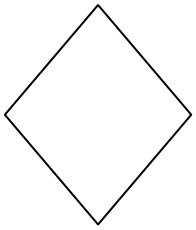

Select all the nonagons.

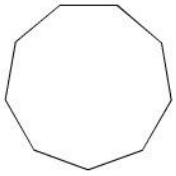

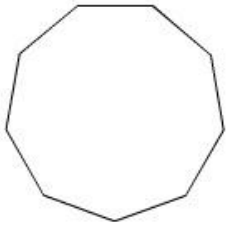

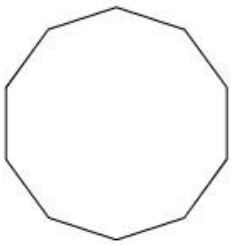

Select all the Rectangles

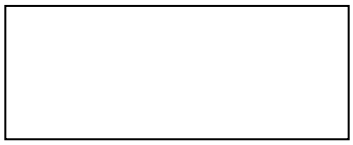

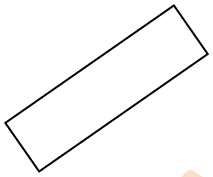

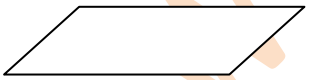

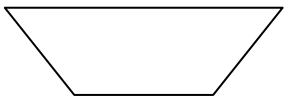

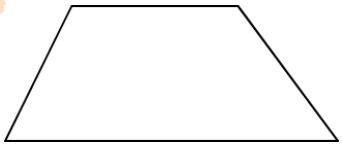

What is this?

Pyramid

Decagon

Trapezoid

Nonagon

www.K6Math.com