Select all the Triangles

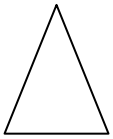

O

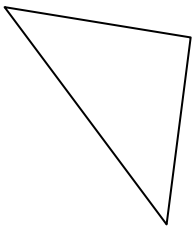

O

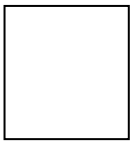

O

Select all the Rectangles

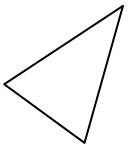

O

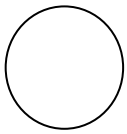

O

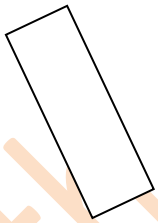

O

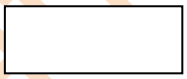

O

Select all the Squares

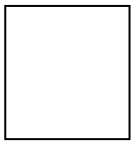

O

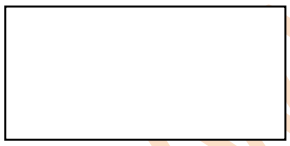

O

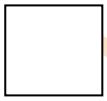

O

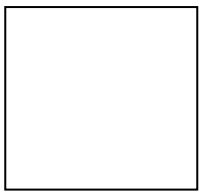

O

Which of these is a Triangle?

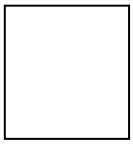

O

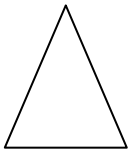

O

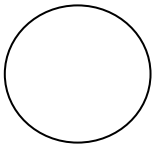

O

www.K6Math.com