How many shapes can you count? Write your answer in the shapes below.

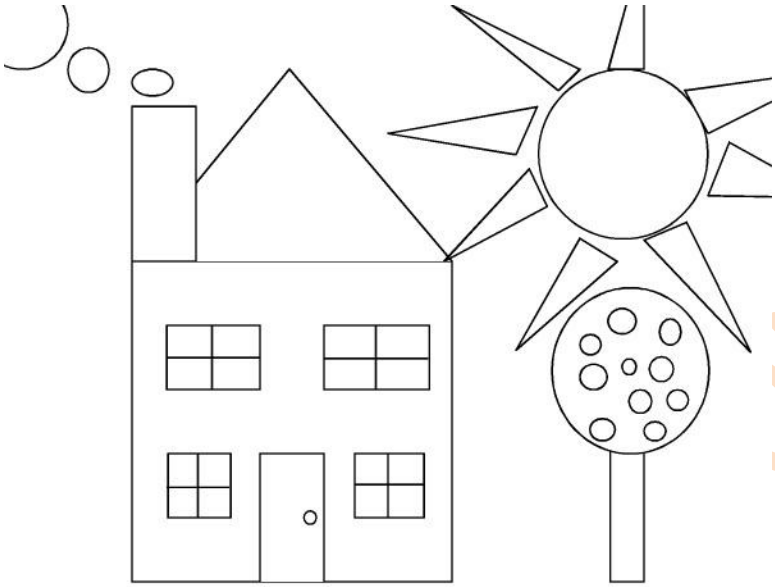

Squares

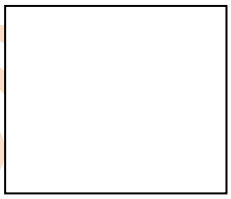

Rectangles

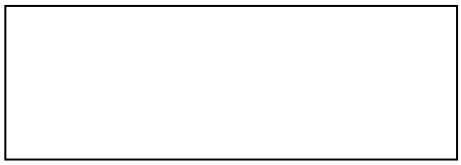

Circles

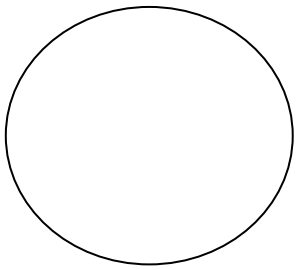

Triangles

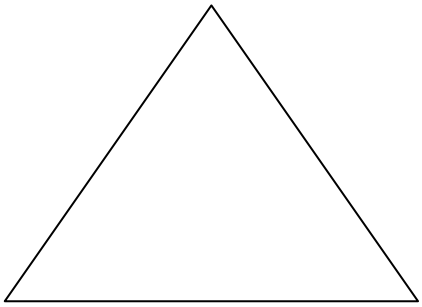

www.K6Math.com