Which shape has less vertices?

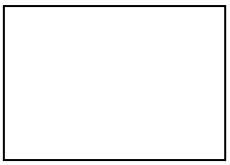

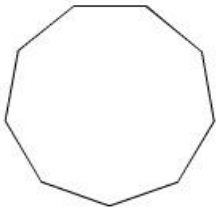

Which shape has less sides?

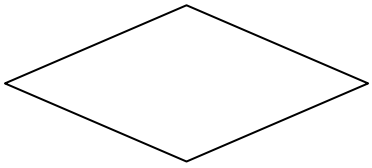

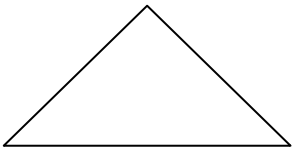

Which shape has more sides?

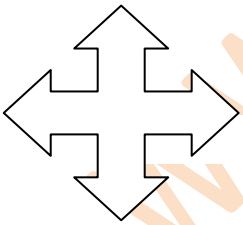

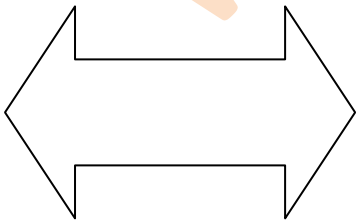

Which shape has less vertices?

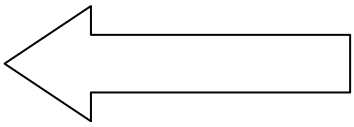

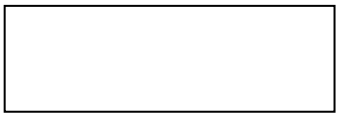

Which shape has more vertices?

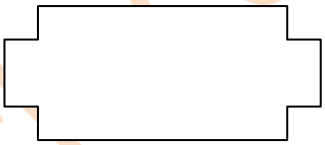

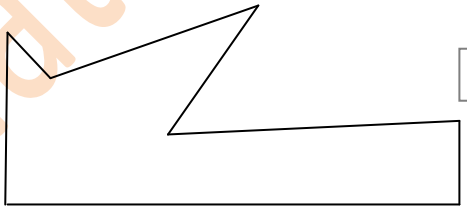

Which shape has more sides?

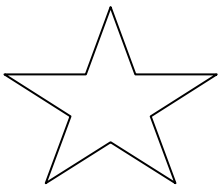

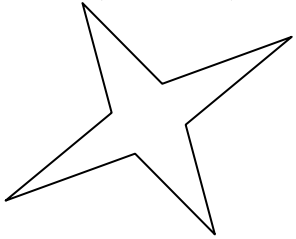

www.K6Math.com