Coordinate Graph Review

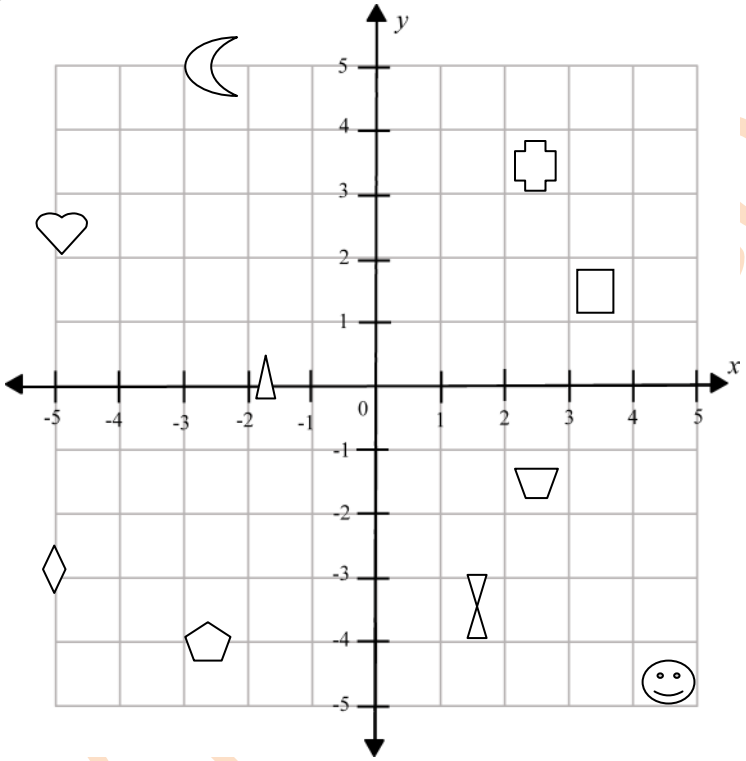

Study this graph; then answer the questions below. Give your answers in whole numbers or decimals rounded to the nearest 0.5. Ensure your answer is in the correct mathematical format i.e. (x,y).

Where is the 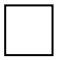 _____

Where is the 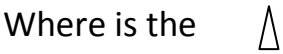 _____

Where is the 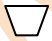 _____

Where is the 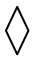 _____

Where is the 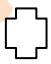 _____

Where is the 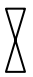 _____

Where is the 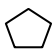 _____

Where is the 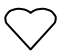 _____

Where is the 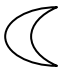 _____

Where is the 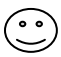 _____

www.K6Math.com