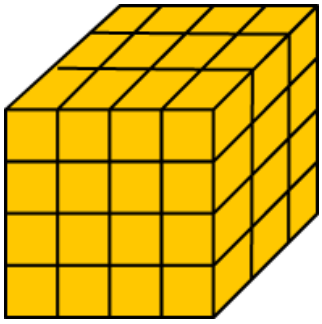

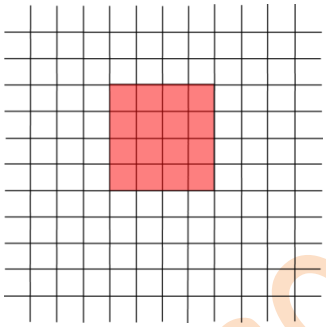

**Look at the first image. The second image is what you can see from either the top or the front. Indicate the correct option.**

Top View ☐
Front View ☐
Could be either view ☐

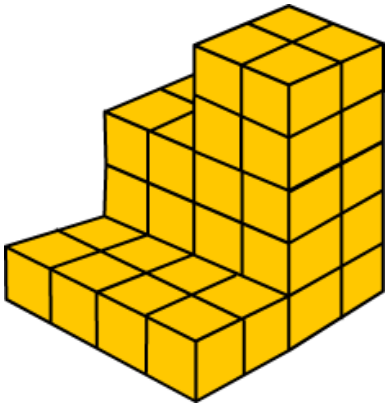

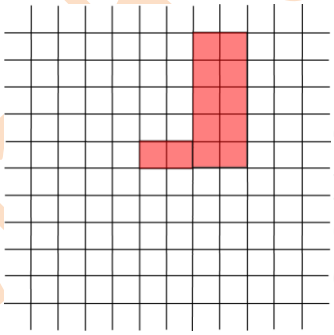

Top View ☐
Front View ☐
Could be either view ☐

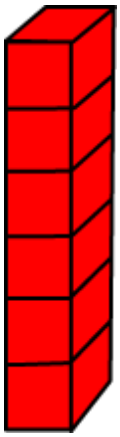

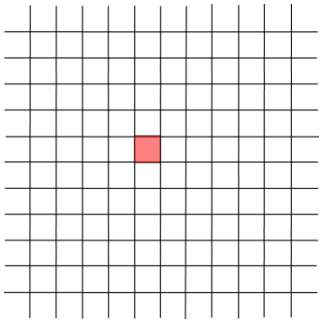

Top View ☐
Front View ☐
Could be either view ☐

www.K6Math.com